BİLSEM

HAZIRLIK KİTABI

Çağrışım Yapma

Şekil Analizi

Parça Bütün İlişkisi

Görsel Hafıza

Sayısal Hafıza

Sayısal Muhakeme

Üç Boyutlu Düşünme

Dikkat ve Zeka Geliştirme

3. SINIF

Veysel AYGÜN

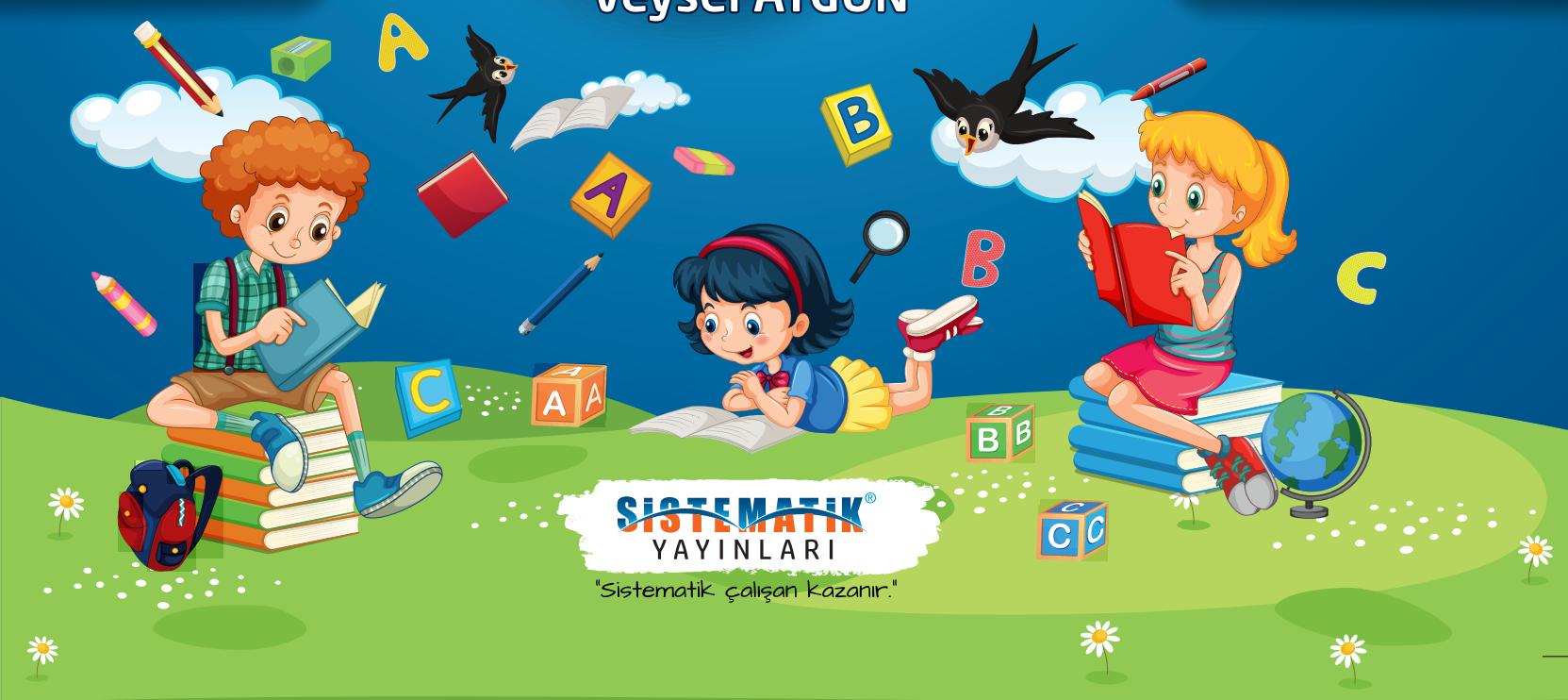

SİSTEMATİK® YAYINLARI
"Sistematik çalışan kazanır."

1. BÖLÜM: ÇAĞRIŞIM YAPMA

Çağrışım yapma bölümündeki soruların görselleri belli bir kurala göre verilmiştir. Bu kurala göre "?" yerine gelmesi gereken seçeneği belirtiniz.

1.

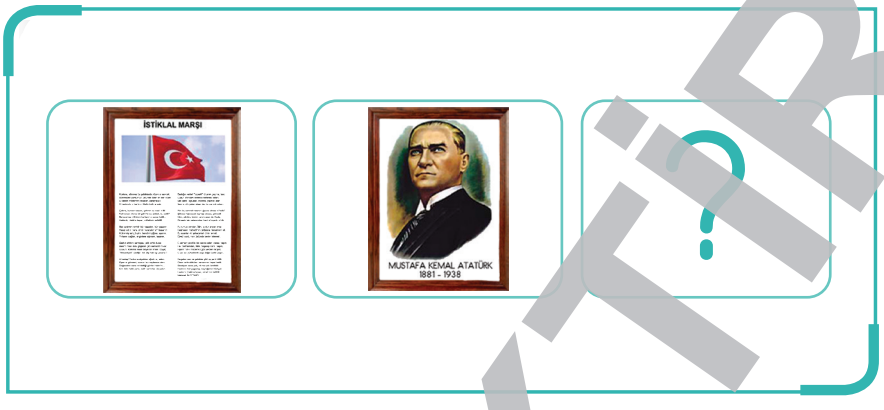

A) 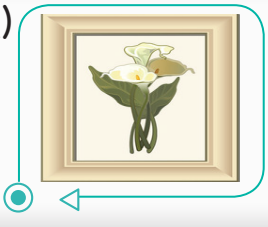

B) 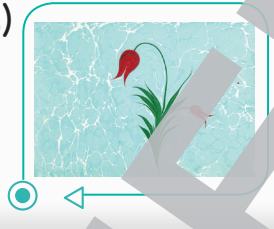

C) 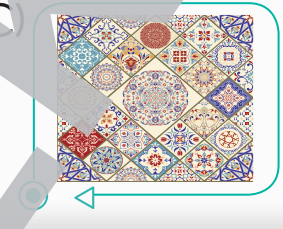

D) 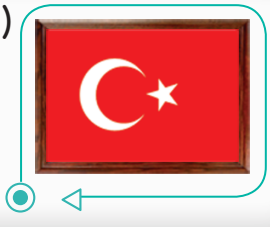

2.

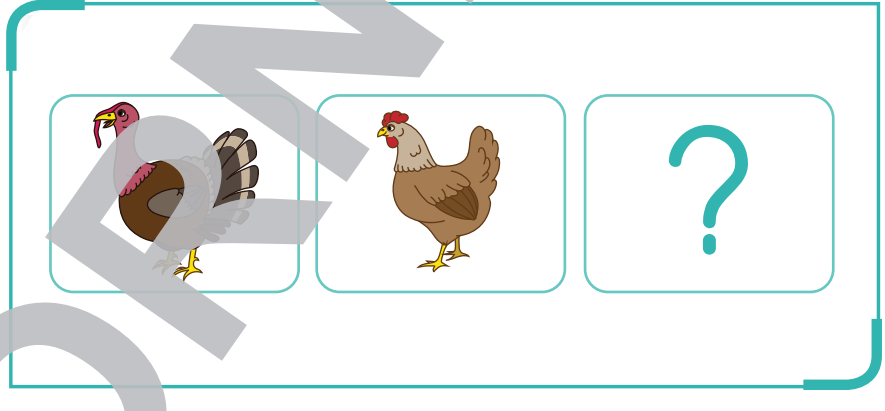

A) 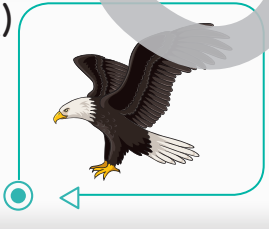

B) 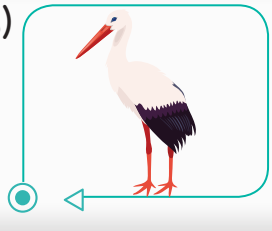

C) 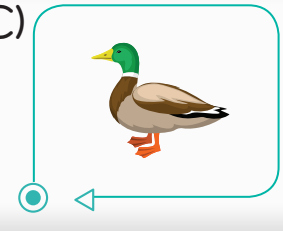

D) 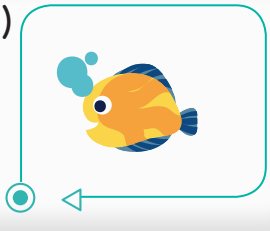

ÖRNEKTİR

ÇAĞRIŞIM YAPMA

1.

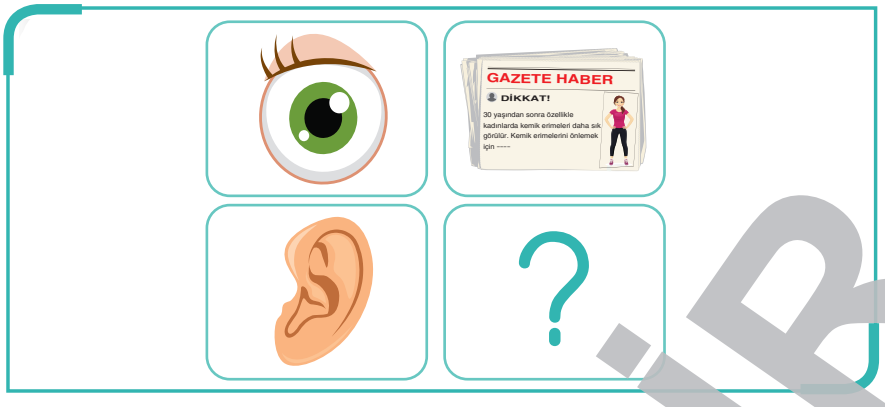

A) 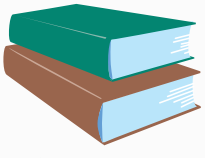

B) 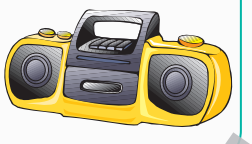

C) 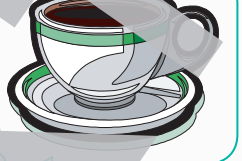

D) 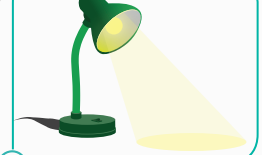

2.

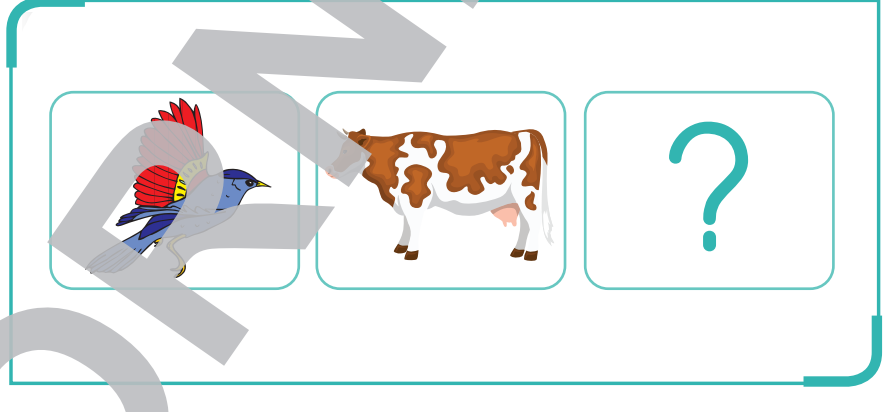

A) 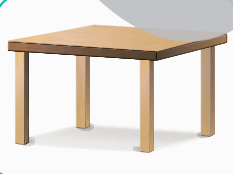

B) 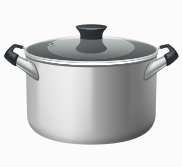

C) 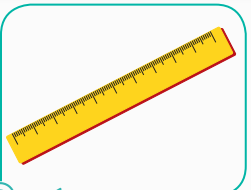

D) 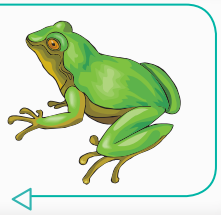

ÖRNEKTİR

ÇAĞRIŞIM YAPMA

Çağrışım yapma bölümündeki soruların görselleri belli bir kurala göre verilmiştir. Bu kurala göre "?" yerine gelmesi gereken seçeneği belirtiniz.

1.

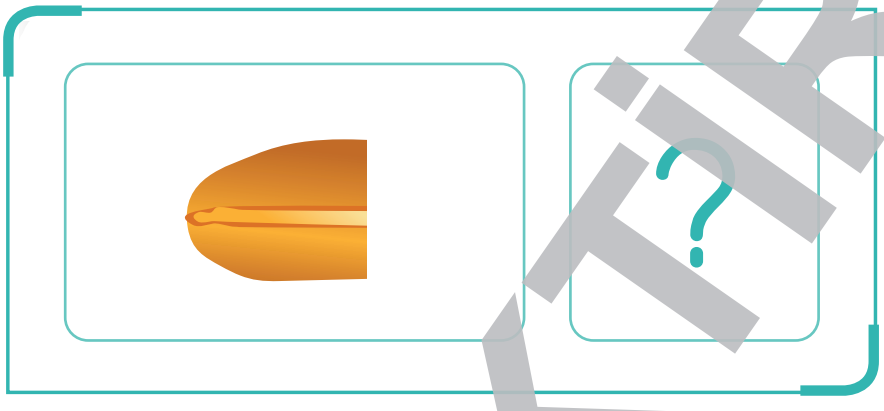

A) 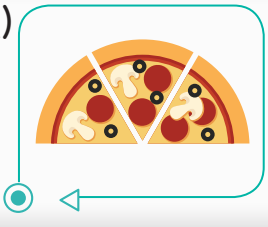

B) 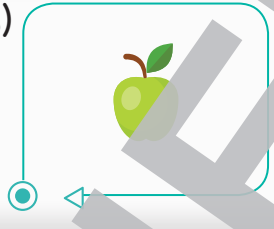

C) 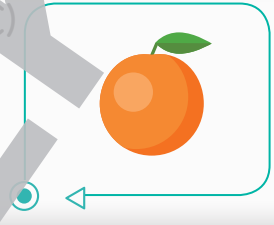

D) 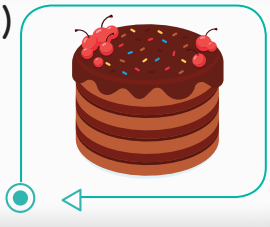

2.

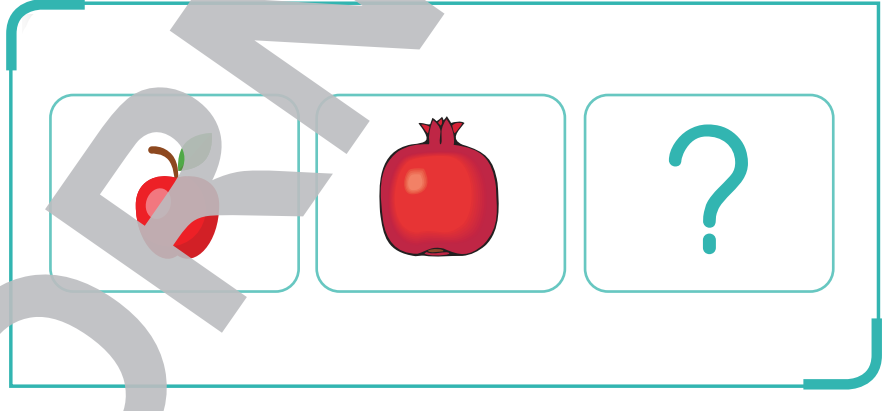

A) 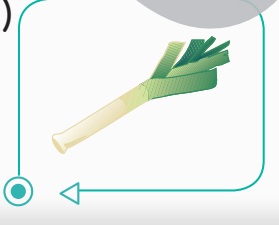

B) 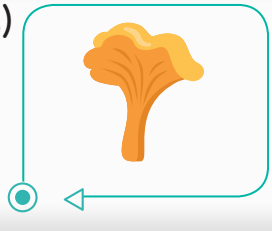

C) 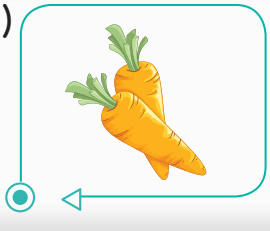

D) 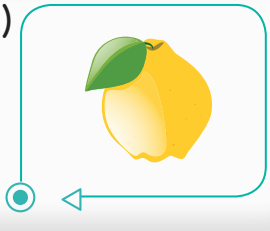

ÖRNEKTİR

2. BÖLÜM: ŞEKİL ANALİZİ

Şekil analizi bölümündeki soruların görselleri belli bir kurala göre verilmiştir. Bu kurala göre "?" yerine gelmesi gereken seçeneği belirtiniz.

1.

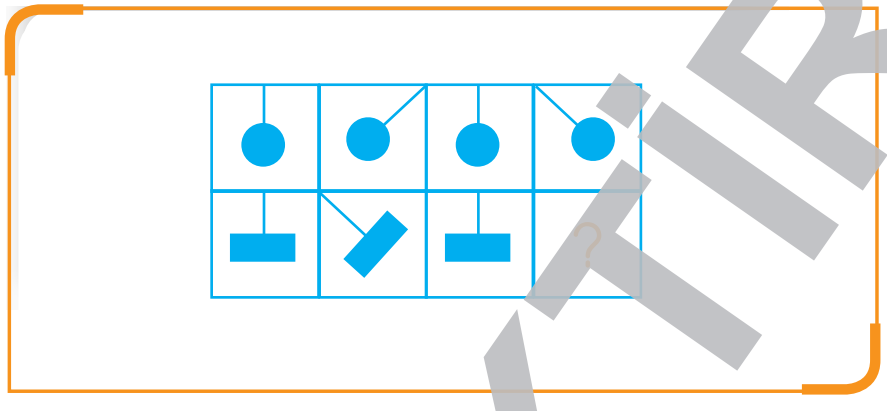

A) 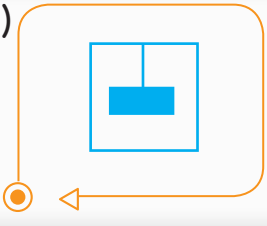

B) 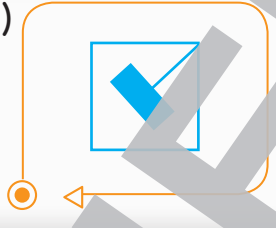

C) 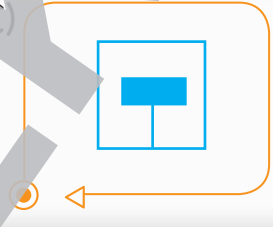

D) 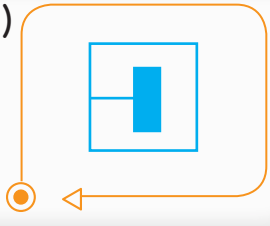

2.

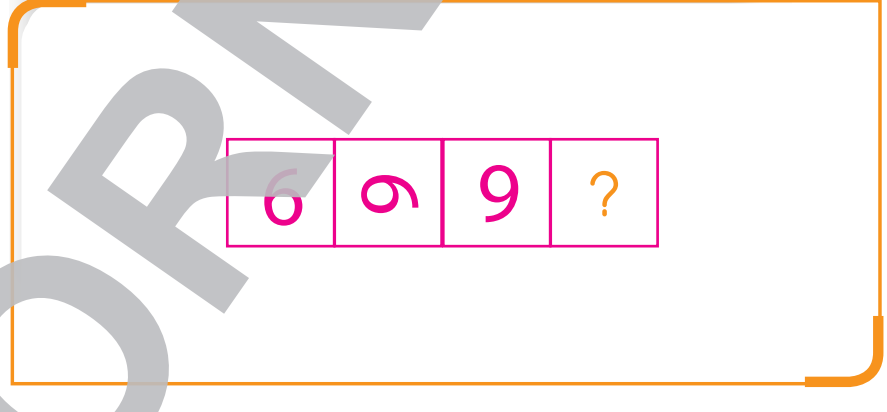

A) 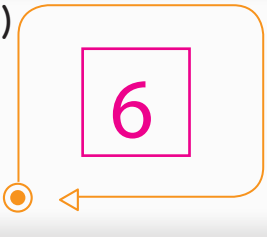

B) 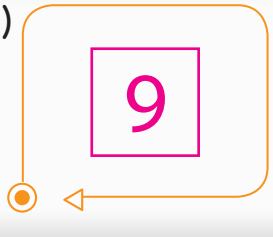

C) 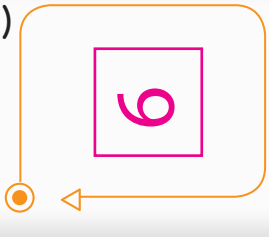

D) 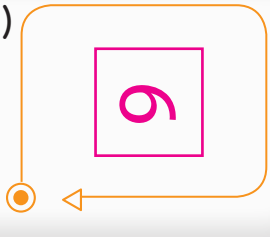

ÖRNEKTİR

ŞEKİL ANALİZİ

Şekil analizi bölümündeki soruların görselleri belli bir kurala göre verilmiştir. Bu kurala göre "?" yerine gelmesi gereken seçeneği belirtiniz.

1.

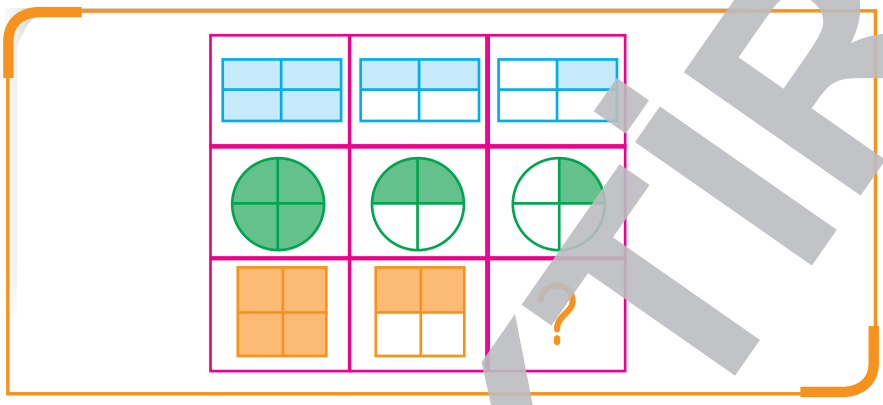

A) 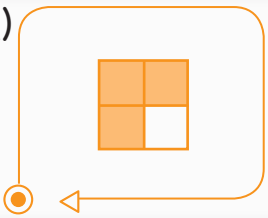
B) 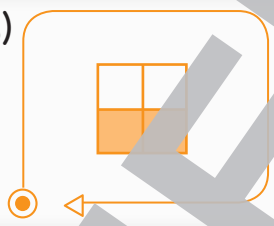
C) 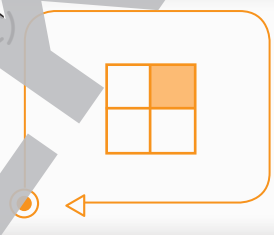
D) 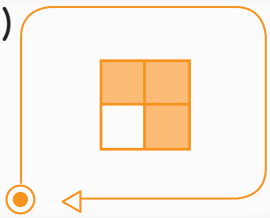

2.

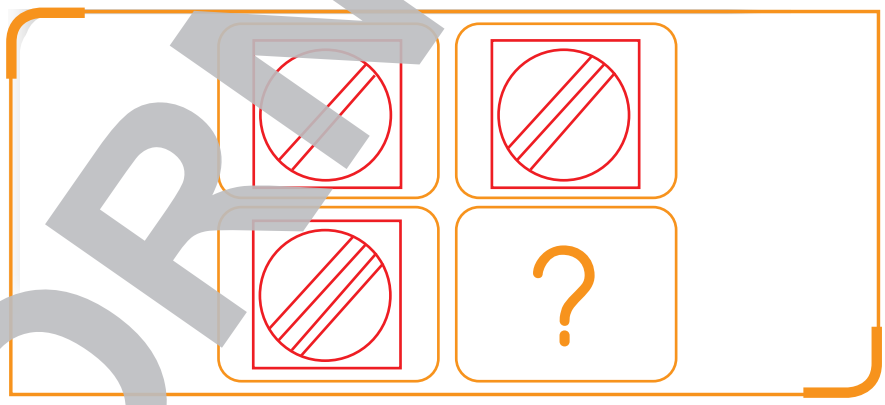

A) 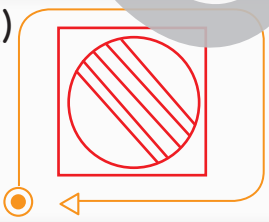
B) 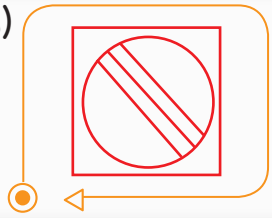
C) 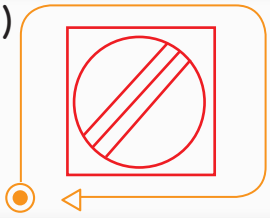
D) 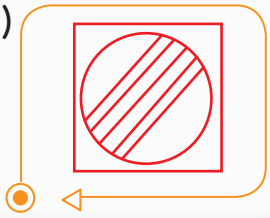

ÖRNEKTİR

ŞEKİL ANALİZİ

1.

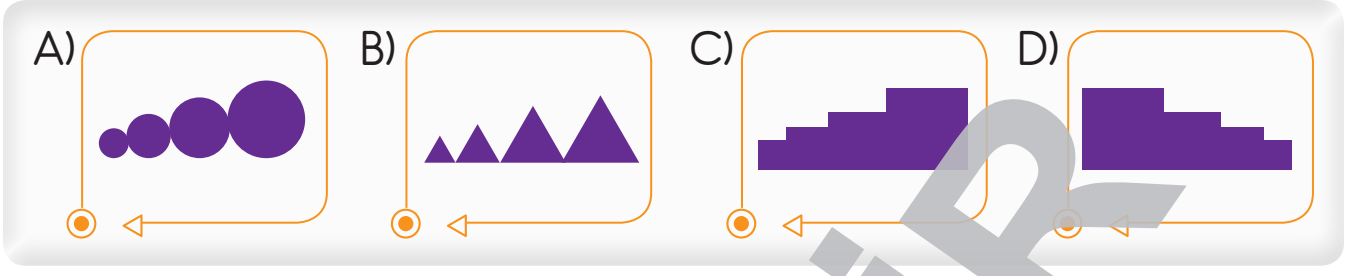

Hangi seçenek farklıdır?

2.

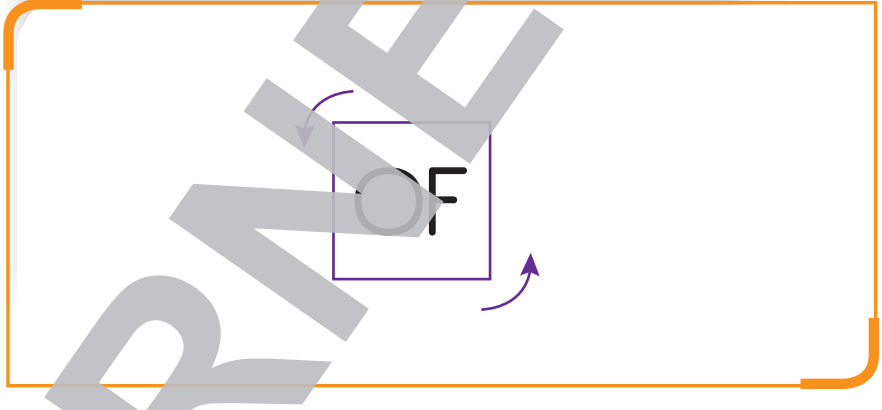

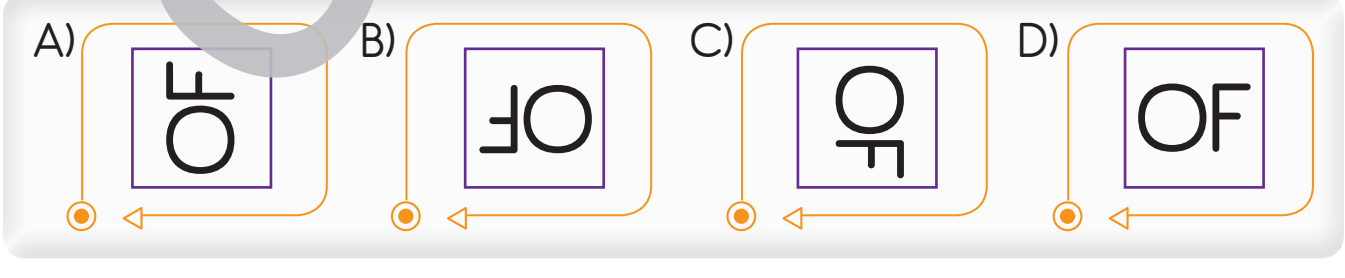

Ok yönünde 2 çeyrek tur çevrildiğinde aşağıdaki şekillerden hangisi gibi olur?

ÖRNEKTİR

3. BÖLÜM: PARÇA BÜTÜN İLİŞKİSİ

Parça bütün ilişkisi bölümündeki görsellerin bir bölümü alınmış ve yerlerine "?" konulmuştur. "?" konulan yere gelmesi gereken görseli belirtiniz.

1.

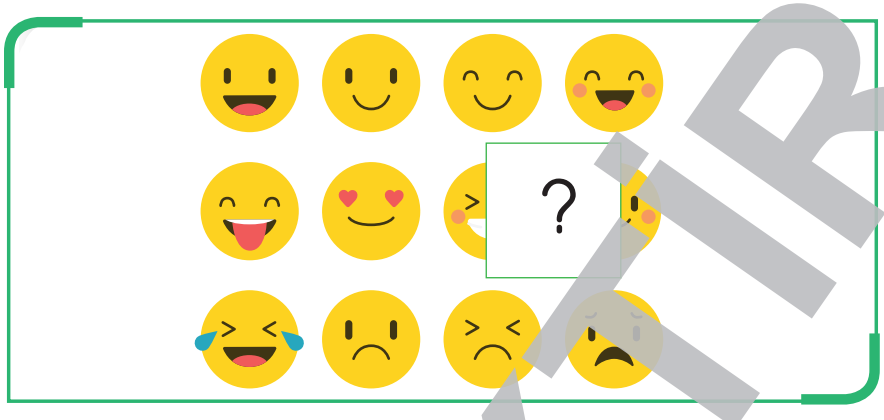

A) 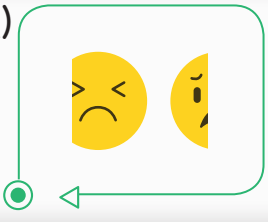

B) 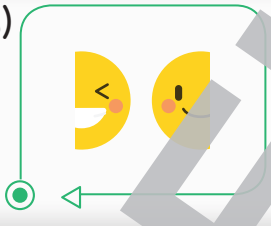

C) 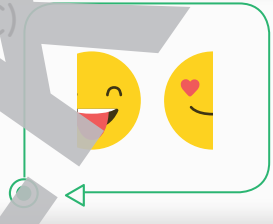

D) 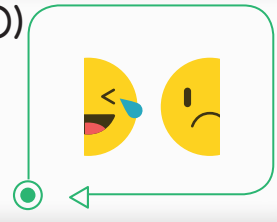

2.

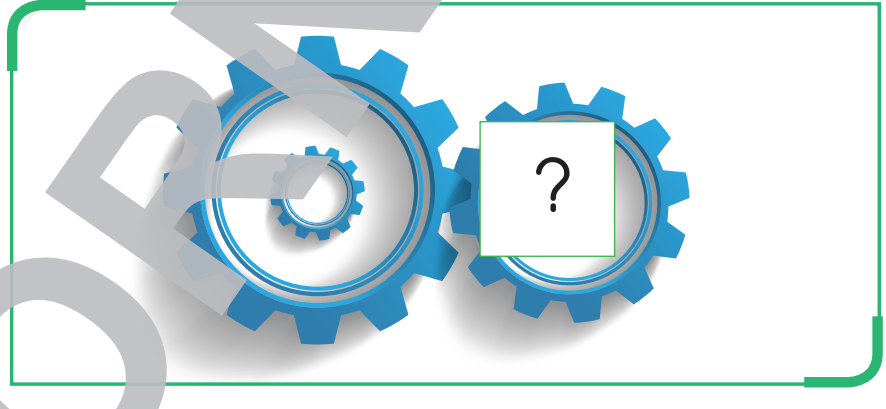

A) 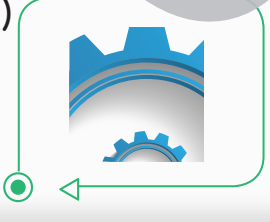

B) 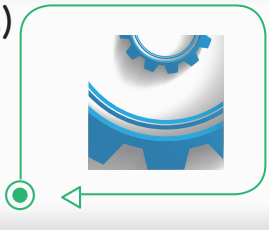

C) 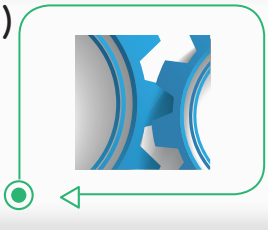

D) 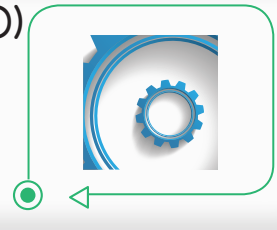

ÖRNEKTİR

PARÇA BÜTÜN İLİŞKİSİ

1.

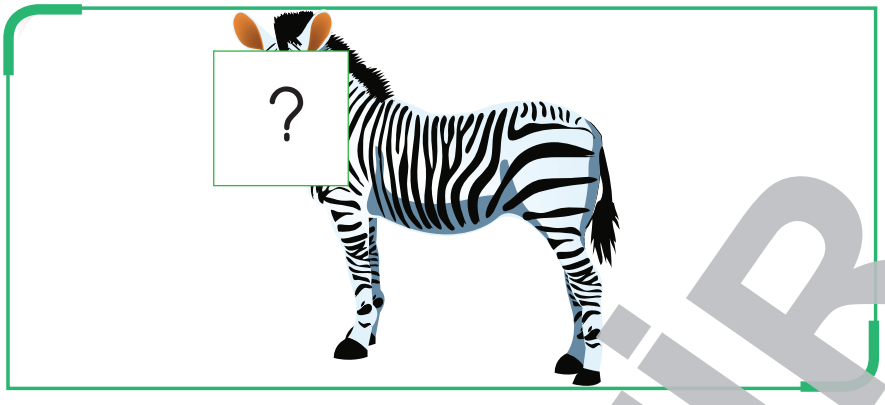

A) 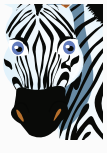

B) 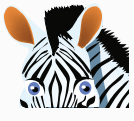

C) 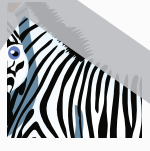

D) 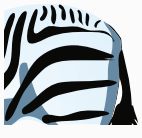

2.

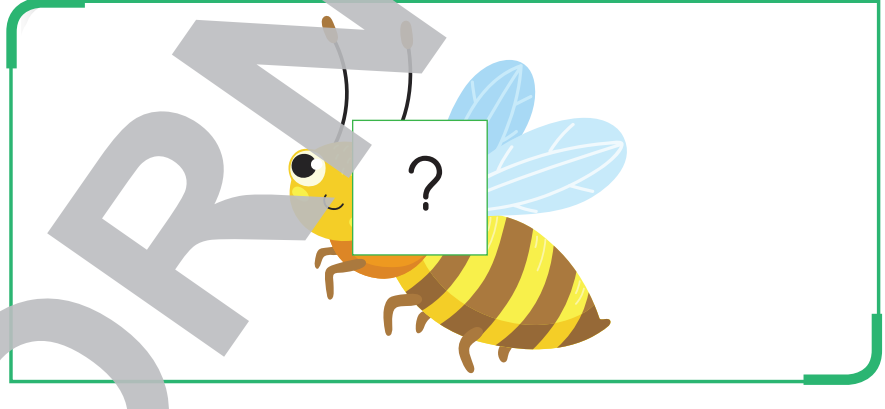

A) 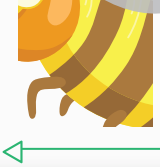

B) 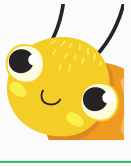

C) 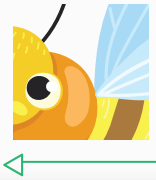

D) 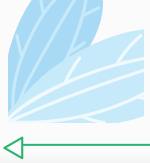

ÖRNEKTİR

PARÇA BÜTÜN İLİŞKİSİ

1.

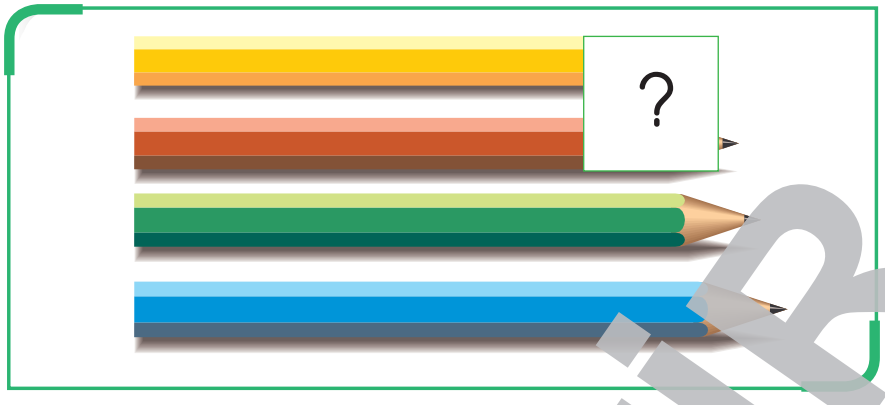

A) 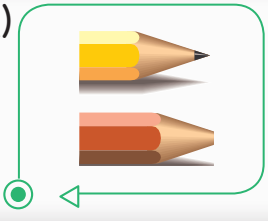

B) 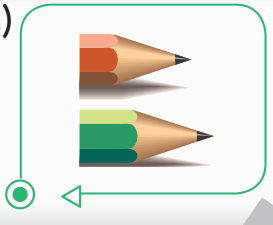

C) 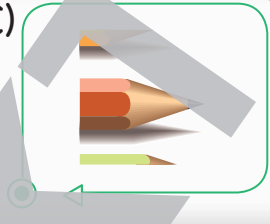

D) 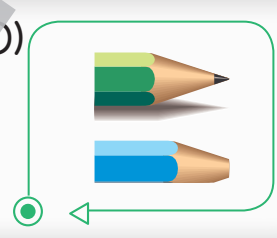

2.

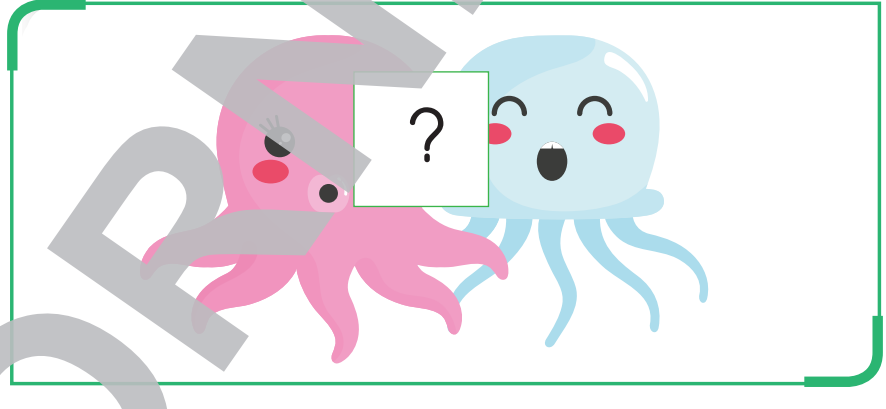

A) 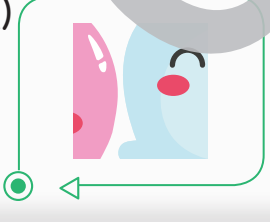

B) 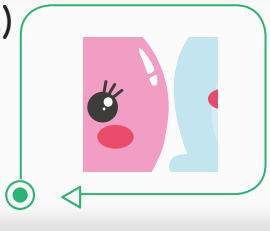

C) 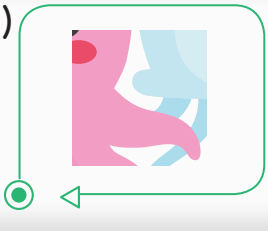

D) 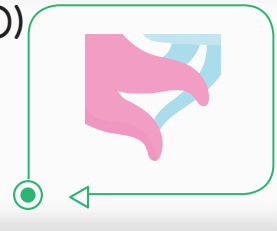

ÖRNEKTİR

1.

Sözcükler		Sayısal Eşleştirme
RA	→	79
AN		96
KA		39

İstenilen Sözcük: ANKARA

Her sözcük bir sayı ile şifrelenmiştir. İstenen sözcüğün şifresi aşağıdakilerden hangisidir?

A) 963949

B) 493996

C) 964936

D) 963979

2.

Şekiller		Sayısal Eşleştirme
▲●	→	43
★▲		84
●■		36
★■		86

İstenilen Şekil : ●▲★

İstenen görselin şifresi aşağıdakilerden hangisidir?

A) 384

B) 483

C) 348

D) 843

ÖRNEKTİR

1.

(30,3) ⟷ (20,2) ⟷ (10,?)

Yukarıdaki soru işareti yerine aşağıdakilerden hangisi gelmelidir?

A) 1 B) 2 C) 3 D) 4

2.

TAVUK	⟷	5
KAZ	⟷	3
KEDİ	⟷	4
AT	⟷	?

Hayvanlar ve sayılar arasında bir ilişki vardır. Buna göre, "?" yerine ne gelmelidir?

A) 1 B) 2 C) 3 D) 4

ÖRNEKTİR

ÜÇ BOYUTLU DÜŞÜNME

1.

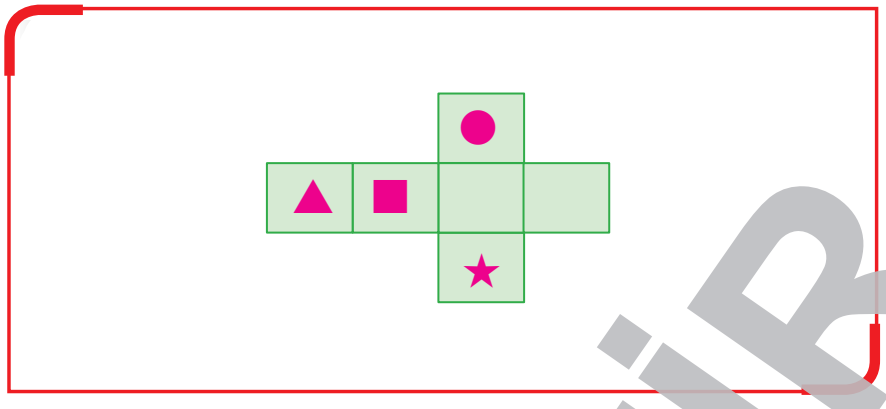

Şeklin küp hali aşağıdakilerden hangisi olabilir?

A) 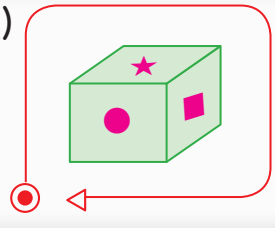

B) 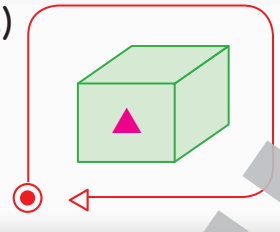

C) 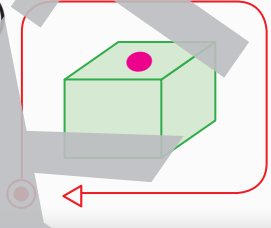

D) 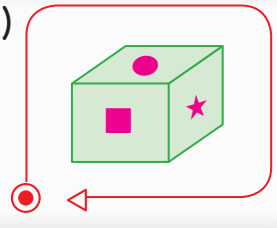

2.

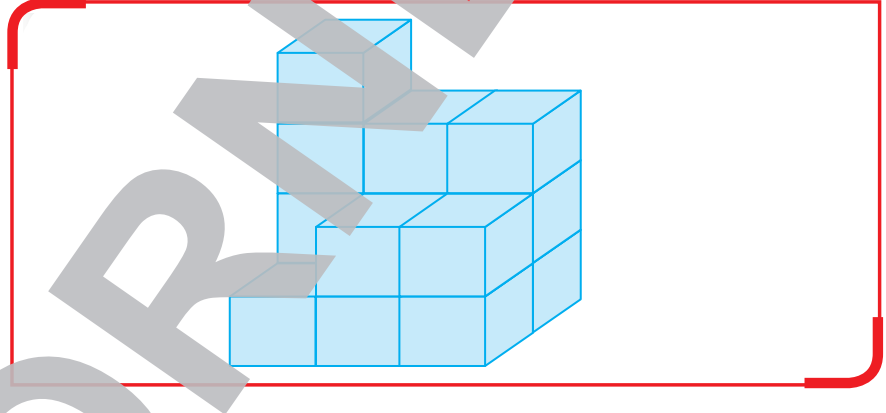

Yukarıdaki şekilde görünen kaç yüz vardır?

A) 20

B) 18

C) 19

D) 22

ÖRNEKTİR

ÜÇ BOYUTLU DÜŞÜNME

1.

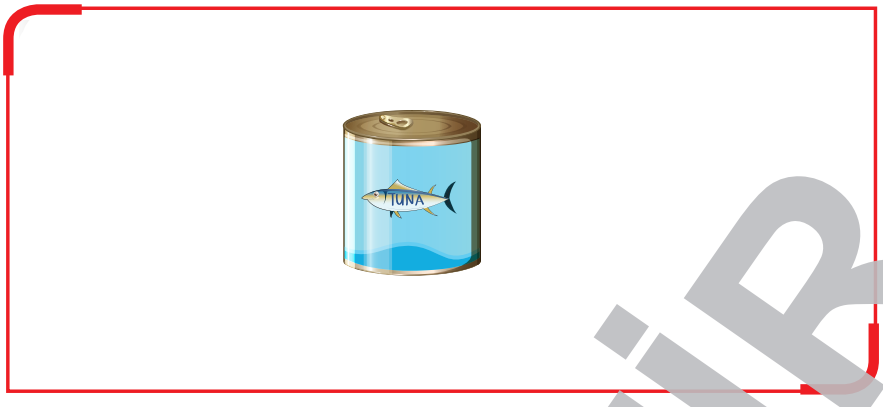

Konserve kutusunun açılımı aşağıdakilerden hangisine benzer?

A) 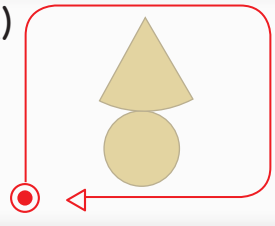

B) 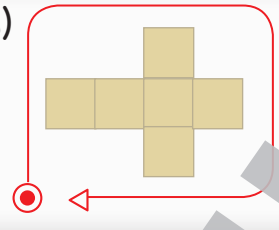

C) 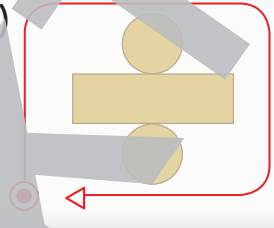

D) 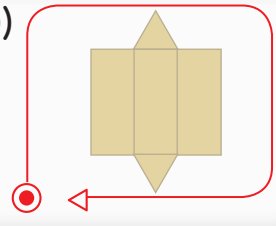

2.

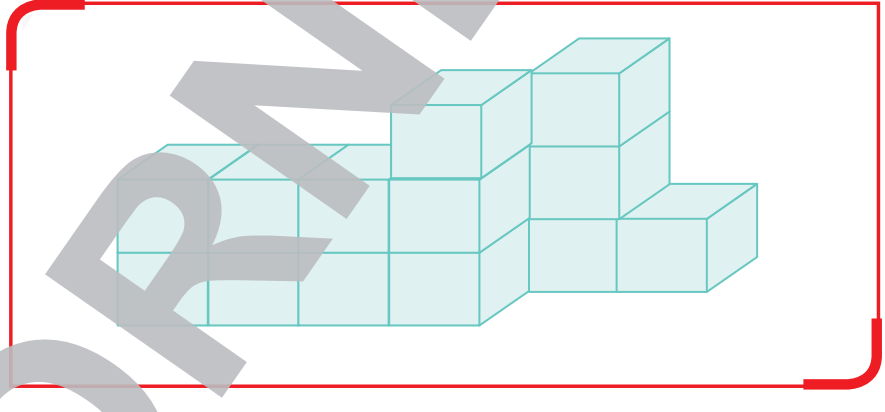

Şekilde 3 yüzü görünen küp sayısı kaçtır?

A) 3

B) 4

C) 5

D) 6

ÖRNEKTİR

1.

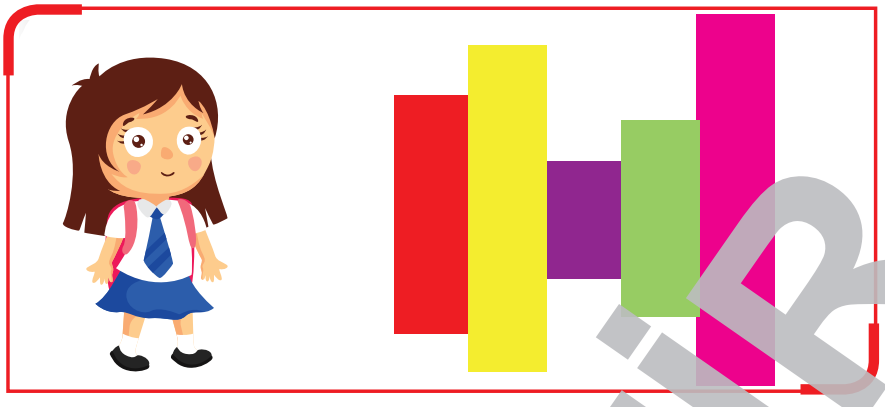

Aygün, şekle baktığında hangi renkteki blokları göremez?

A) Sarı Mavi

B) Mor Yeşil

C) Sarı Mor

D) Mor Yeşil

2.

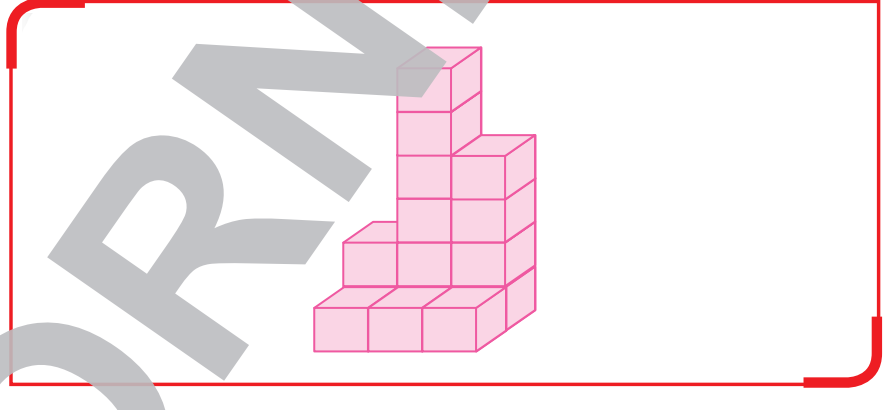

Şekildeki görünün küp sayısı kaçtır?

A) 13

B) 14

C) 16

D) 17

ÖRNEKTİR

1.

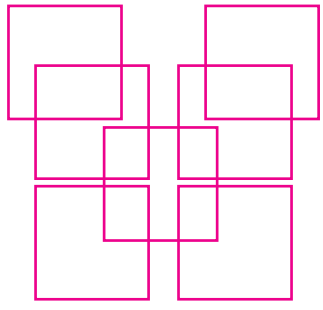

Şekilde kaç kare vardır?

A) 6 B) 7 C) 9 D) 10

2.

■ + 10 = 60

■ + ▲ = 80 ise ■ – ▲ = ?

"?" yerine aşağıdakilerden hangisi gelmelidir?

A) 30 B) 20 C) 10 D) 0

ÖRNEKTİR